CP Geometry

Feb 26- Mar 1, 2024
Chapter 7 Polygons Continue

This week's objectives from Chapter 7.

7.2 & 7.3

	CC State Standards	CC Mathematical Practice Focus
Essential Question: What are the properties of parallelograms?		
Lesson Objective(s): Students will use properties to find side lengths and angles of parallelograms. Students will use parallelograms in the coordinate plane.	HSG-CO.C.11 HSG-SRT.B.5 HSG-MG.A.1 HSG-MG.A.3	MP2, MP3, MP6, MP8

7.4

Essential Question: What are the properties of the diagonals of rectangles, rhombuses, and squares?

	CC State Standards	CC Mathematical Practice Focus
Lesson Objective(s): Students will use properties of special parallelograms. Students will use properties of diagonals of special parallelograms. Students will use coordinate geometry to identify special types of parallelograms.	HSG-CO.C.11	MP2, MP3, MP6,

7.5

Lesson Objective(s): Students will use properties of trapezoids.
Students will use the Trapezoid Midsegment Theorem to find distances.
Students will use properties of kites.
Students will identify quadrilaterals.

Previous Learning: Students have learned the properties of parallelograms, rectangles, rhombuses, and squares in previous lessons. Students should also already be familiar with trapezoids and kites.

New Vocabulary: trapezoid, bases, base angles, legs, isosceles trapezoid, midsegment of a trapezoid, kite

Week Overview: Feb 26- Mar 1, 2024

Monday	-	Practice w/ Special Parallelograms Ch 7.4 Section
		by doing online assignment BIM and finish for homework
Tuesday	-	Lesson on 7.5 section OTHER special QUADs
		KITE
		TRAPEZOID and its isosceles version
Wednesday	-	Practice 7.5 with BIM and worksheet “Puzzletime 7.5”
Thursday	-	Review for TEST on Chapter 7
Friday	-	TEST on Chapter 7 (2 out for field trip)

MONDAY

Warmup Watch:

Link to youtube video that is an animation of these properties:www.youtube.com/watch?v=1xH9ry_2I88

Check and Close Homework Forms / Check 7.4 Practice A

Work on 7.4 BIM online

TUESDAY

Warmup with PG 9 in packet - 7.4 “Warmup” # 1-6 as links to parallel lines

- Use as link to Trapezoid only have one set so opposite angles are NOT congruent and only 2 sets of supplementary consecutive angles.
- Use isosceles trapezoid as a symmetrical vertical fold down through base sides

Student Journal

- notes on pgs. 215 - 219

- practice with pgs 219 problems

Homework pg. 8 in packet the Puzzletime

Announce tutoring 9 th period today but not after school

Wednesday - practice day

Warmup - Packet pg 11 on 7.5 Practice A # 5-7

Next : Discuss # 8 the proof together

Review last nights homework questions

Assign online BIM 7.5 Practice - only the darkened textbook problems

1	2	3*	4	5*	6	7*	8	9*	10
11	12	13*	14	15*	16	17*	18	19	20
21*	22	23*	24	25	26	27	28	29	30
31	32	33	34	35	36	37	38	39	40
41	42	43	44	45	46	47	48	49	50

THURSDAY

Play this kahoot to help with review

- https://kahoot.it/challenge/03672315?challenge-id=6a35df94-15d6-42bb-9a0b-07404aeef3ff_1708439339263

Review any problems with past homework or assignments

Complete the table of summary notes - chart on pg 13 of packet

Use pg 7 of packet on 7.3 Enrichment of proving parallelogram # 1-8

Friday - TEST day (2 out for field trip will need to do Mon.)

Chapter 7 - all sections so use packet to review sample problems

Day of TEST - collect notes and packet for a grade

TEST - no notes used on it but may have a calculator

PARALLELOGRAM --- defined by 2 pairs of parallel sides

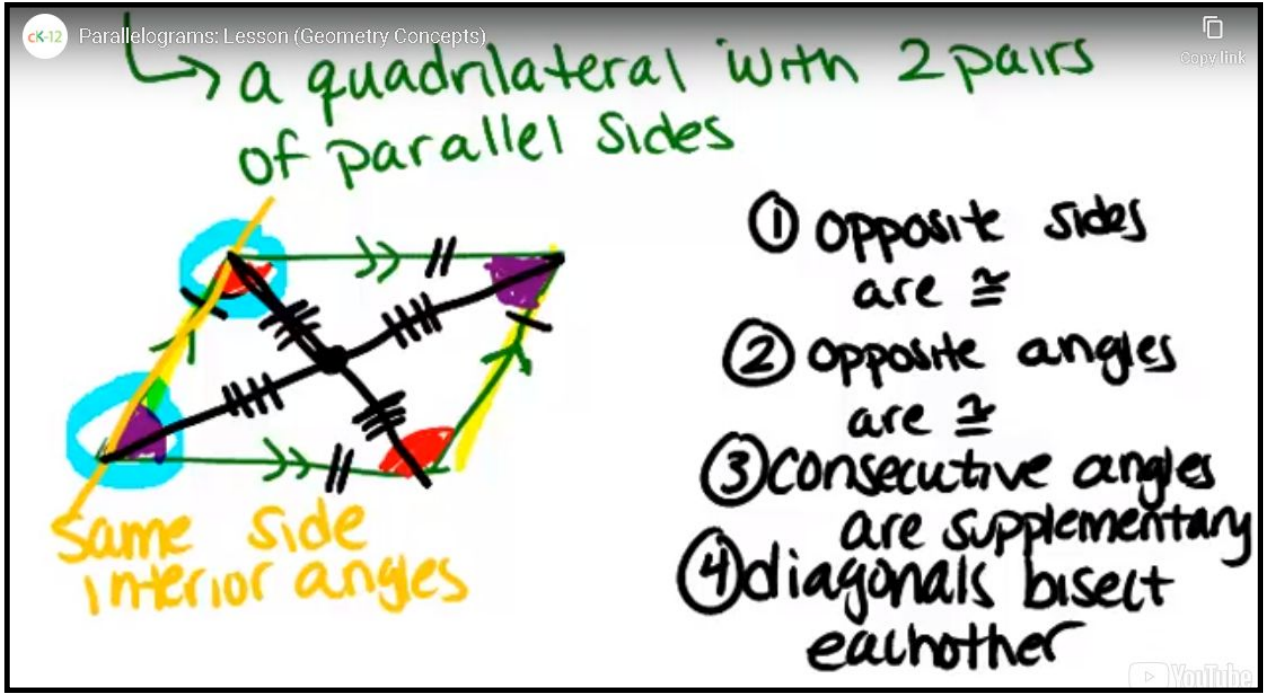

EdPuzzle notes:

Ways to Prove a Quadrilateral Is a Parallelogram

1. Show that both pairs of opposite sides are parallel. *(Definition)*	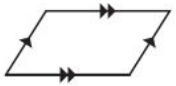
2. Show that both pairs of opposite sides are congruent. *(Parallelogram Opposite Sides Converse)*	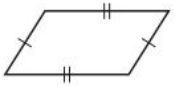
3. Show that both pairs of opposite angles are congruent. *(Parallelogram Opposite Angles Converse)*	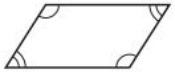
4. Show that one pair of opposite sides are congruent and parallel. *(Opposite Sides Parallel and Congruent Theorem)*	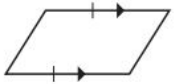
5. Show that the diagonals bisect each other. *(Parallelogram Diagonals Converse)*	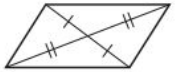

NOTES: focus on DIAGONALs relationships

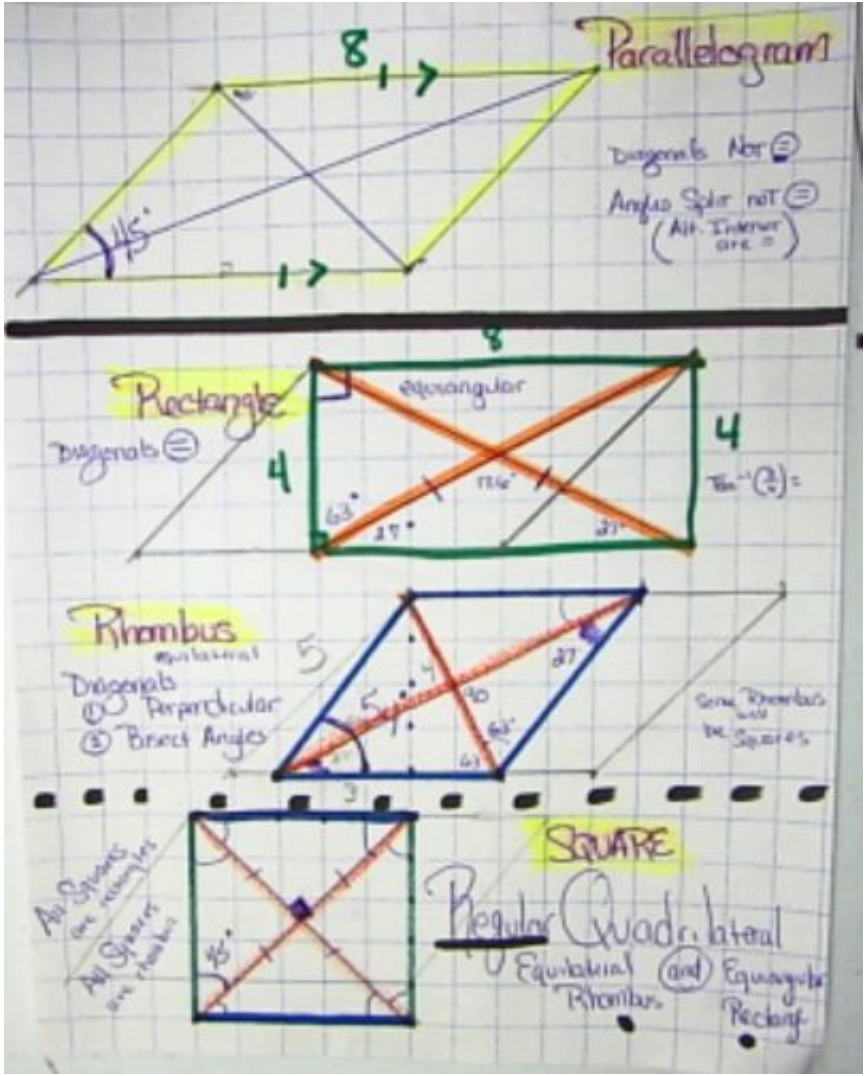

Finishing Drawing Notes for use on TEST and a grade.

Due at time of formal unit test TBA

(10) points total

- Label shape and measures for sides, at least 2 angles at diagonal and polygon vertex intersection. (5)
- Have some notes on diagonals characteristics as properties of the shape. (3)
- Color (2)

After 7.4 lesson - answer these questions (pg. 212 top)

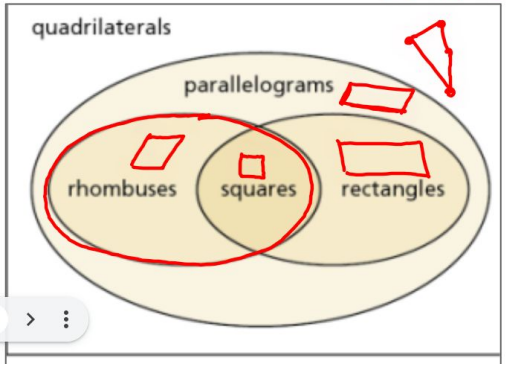

Work with your group to determine whether the statement is sometimes, always, or never true.

1. Squares are rhombuses. Always
2. Rectangles are rhombuses. Sometimes (if square)
3. Parallelograms are squares. Sometimes
4. Squares are parallelograms. Always
5. Rectangles are squares. Sometimes
6. Trapezoids are parallelograms. Never

Name _____ Date _____

7.4 Notetaking with Vocabulary (continued)

Extra Practice

1.

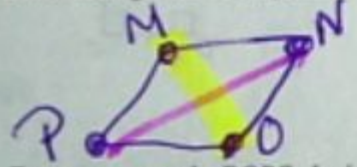

For any rhombus *MNOP*, decide whether the statement $\overline{MO} \cong \overline{NP}$ is *always* or *sometimes* true. Draw a diagram and explain your reasoning.

length

Diagonals

Sometimes as a SQUARE

2.

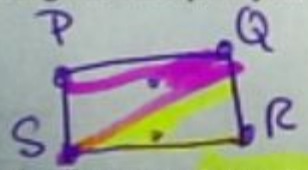

For any rectangle *PQRS*, decide whether the statement $\angle PQS \cong \angle RSQ$ is *always* or *sometimes* true. Draw a diagram and explain your reasoning.

Always (alternating interior angles =)

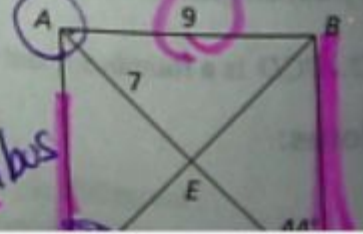

In Exercises 3–5, the diagonals of rhombus *ABCD* intersect at *E*. Given that $m\angle BCA = 44°$, $AB = 9$, and $AE = 7$, find the indicated measure.

3. BC 9 = all sides

4. AC 14 diagonal 7+7

5. $m\angle ADC$ 92

Rhombus